翰林出版

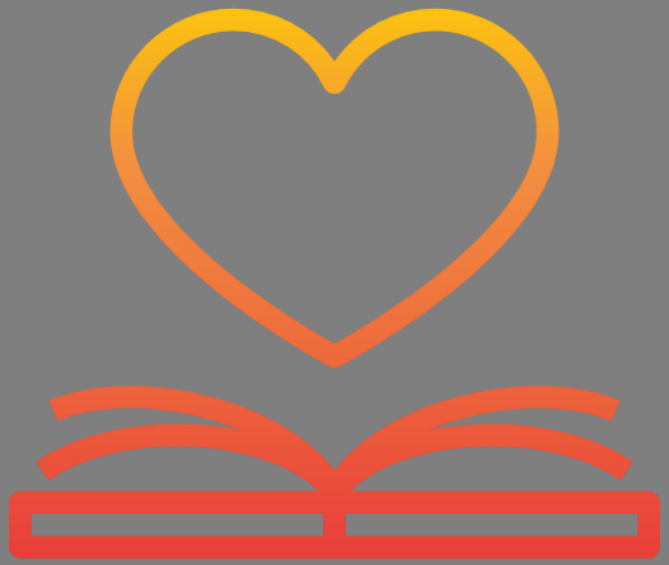

一起玩遊戲，請先想一想答案，再完成問題。

翰林出版

兩隻小老鼠分餅乾，哪一種方法才會剛好等分呢？

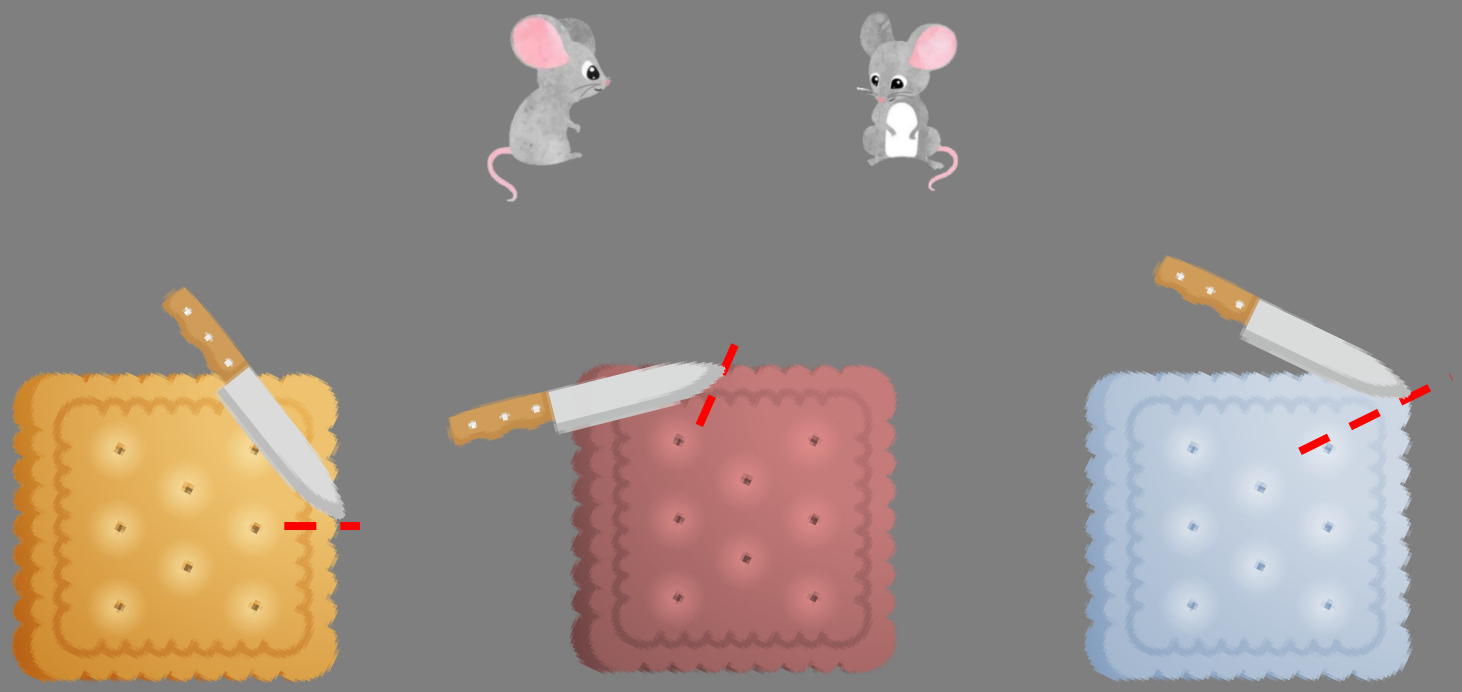

1.請想一想答案。
2.再按一下答案。

翰林出版

兩隻小老鼠分餅乾，哪一種方法才會剛好等分呢？

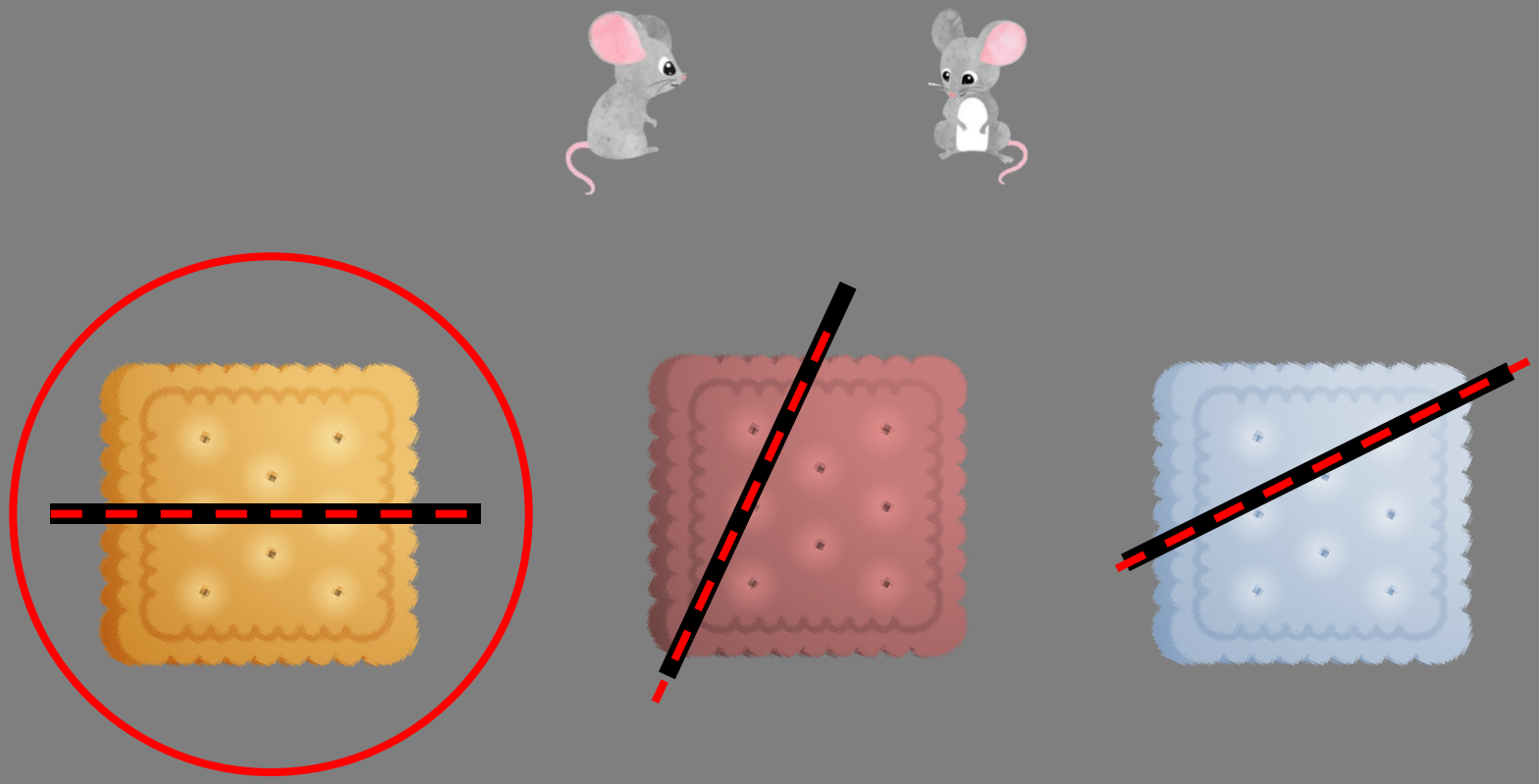

1.請想一想答案。
2.再按一下答案。

翰林出版

五隻小老鼠分餅乾，哪一種方法才會剛好等分呢？

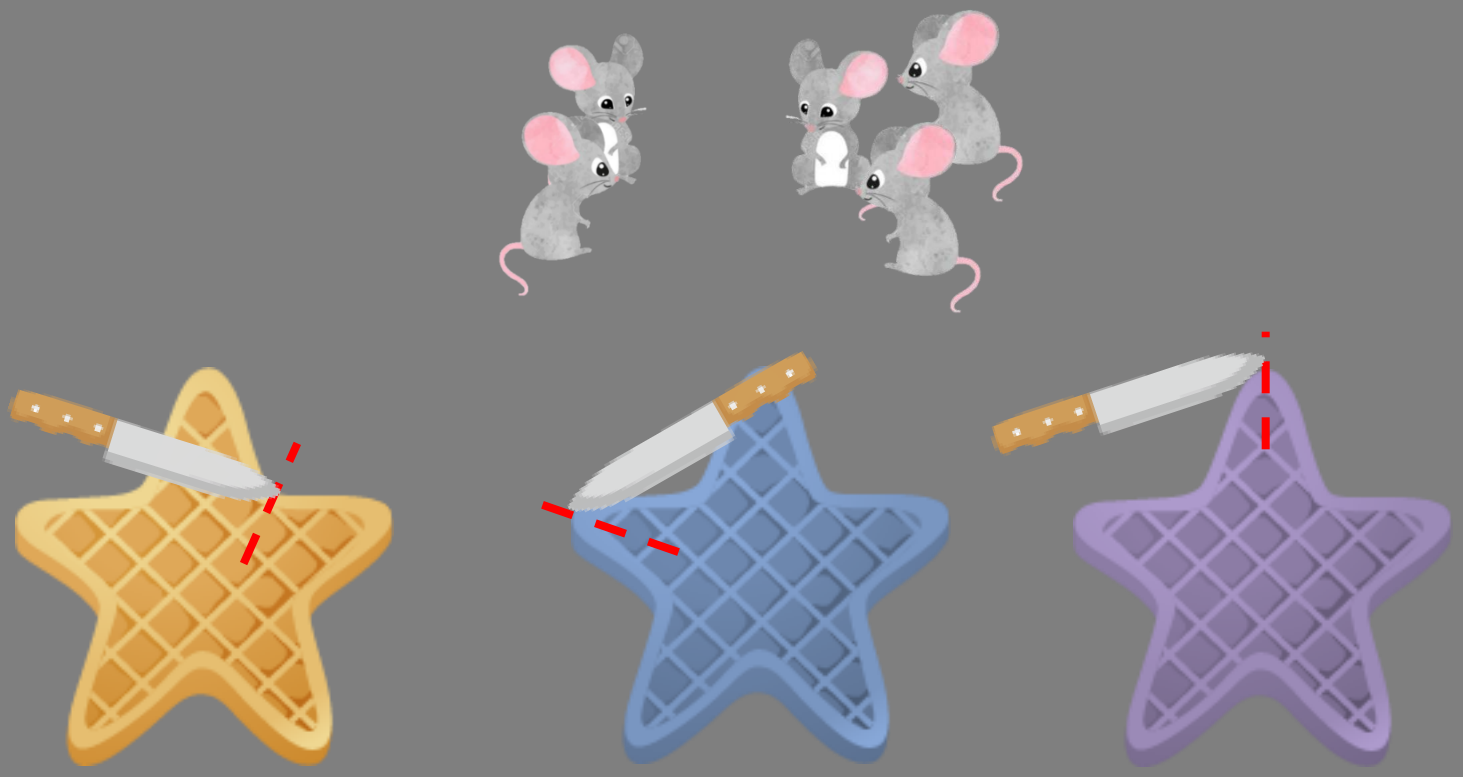

1.請全班共同想答案。
2.教師按一下，出現分法。

翰林出版

五隻小老鼠分餅乾，哪一種方法才會剛好等分呢？

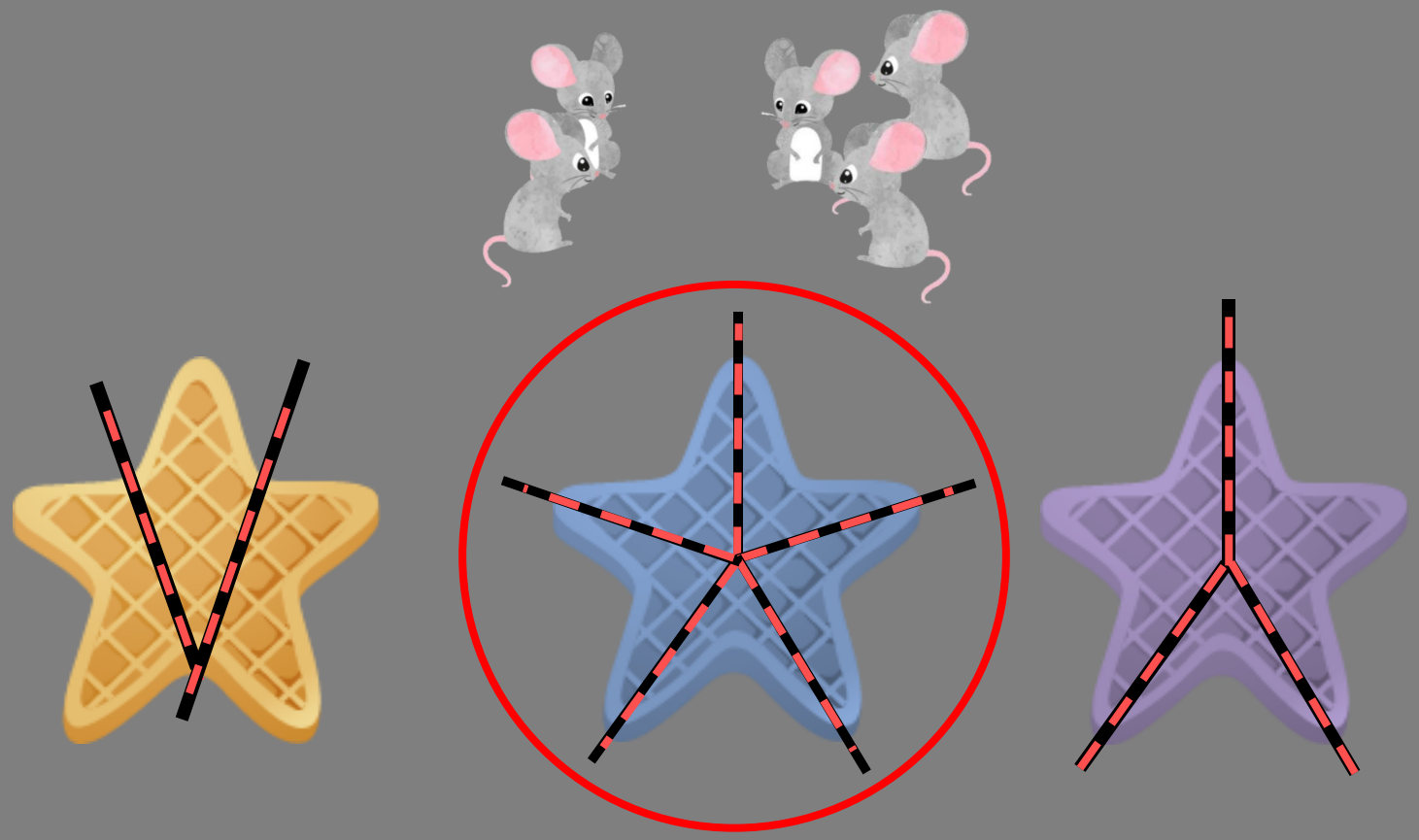

1.請想一想答案。
2.再按一下答案。

翰林出版

三隻小老鼠分餅乾，哪一種方法才會剛好等分呢？

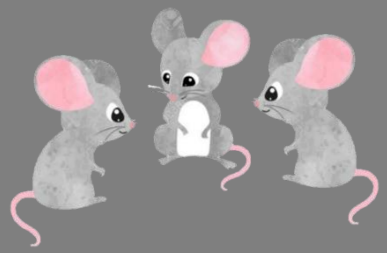

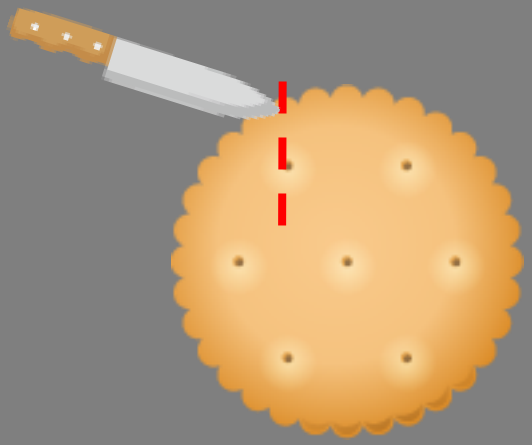

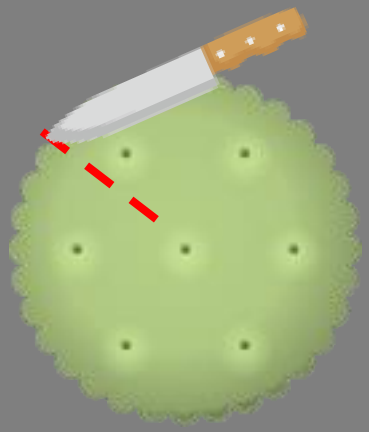

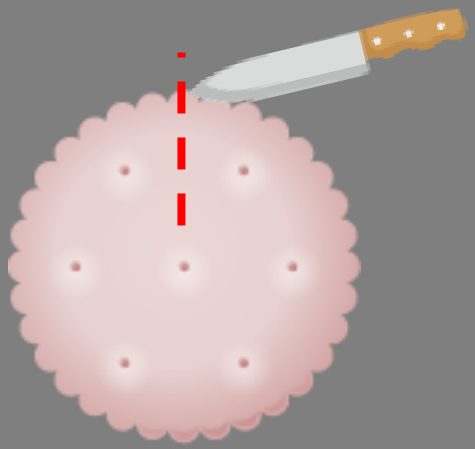

1.請想一想答案。
2.再按一下答案。

翰林出版

三隻小老鼠分餅乾，哪一種方法才會剛好等分呢？

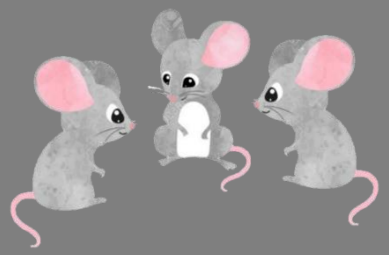

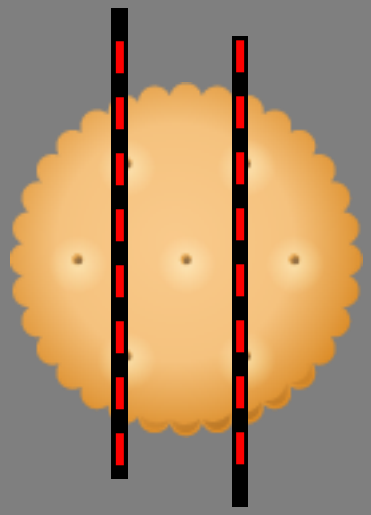

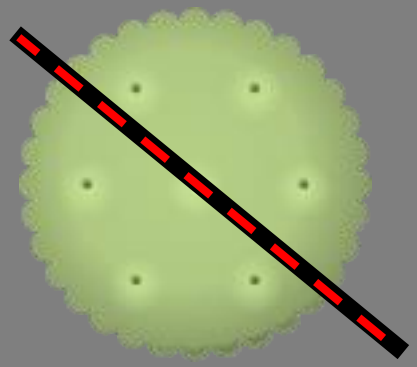

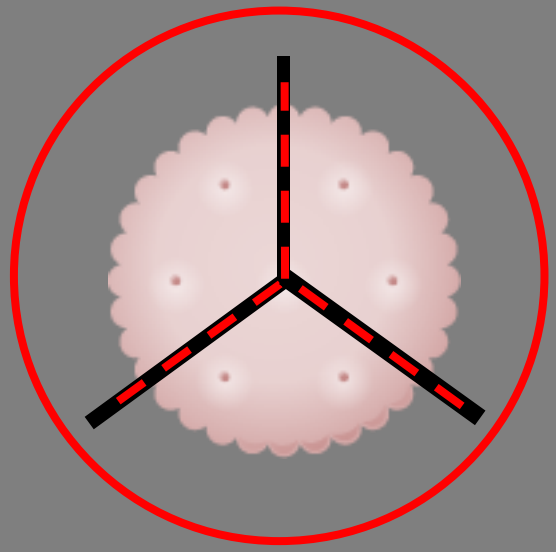

1.請想一想答案。
2.再按一下答案。

翰林出版

四隻小老鼠分餅乾，哪一種方法才會剛好等分呢？

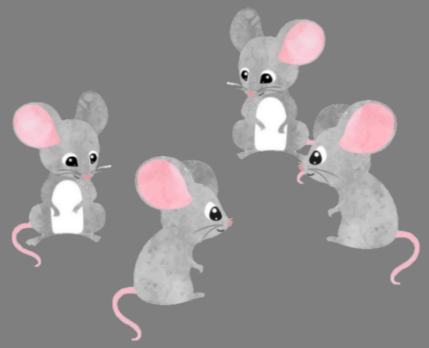

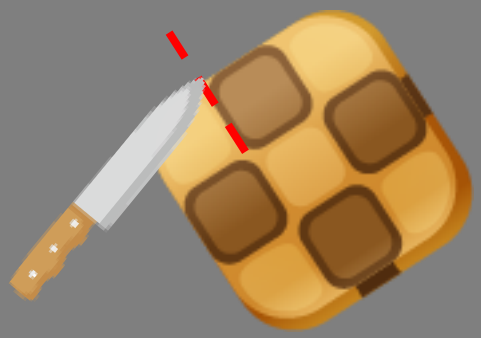

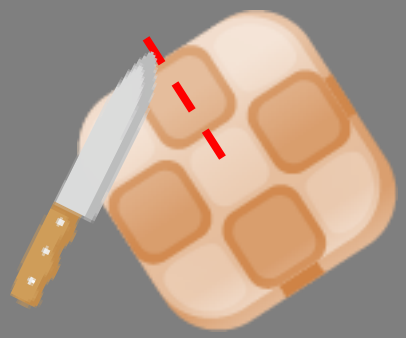

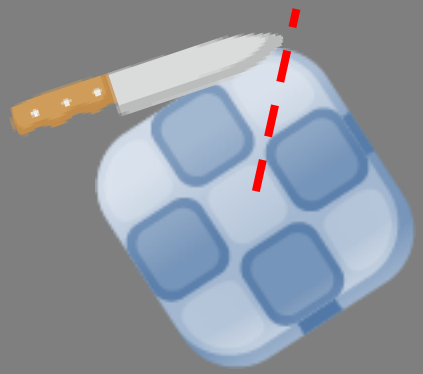

1.請想一想答案。
2.再按一下答案。

翰林出版

四隻小老鼠分餅乾，哪一種方法才會剛好等分呢？

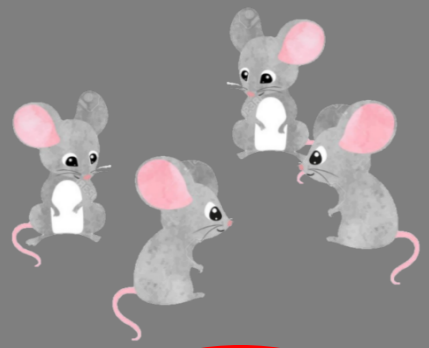

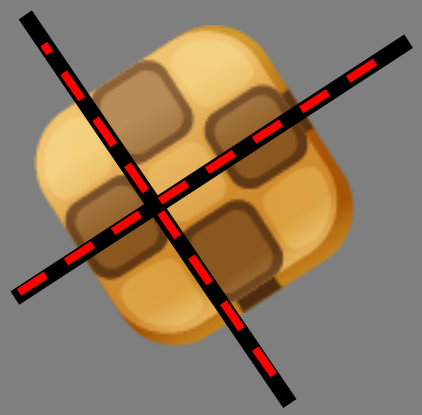

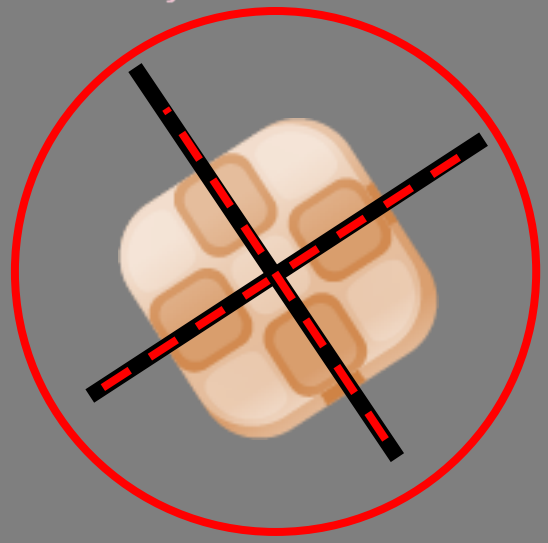

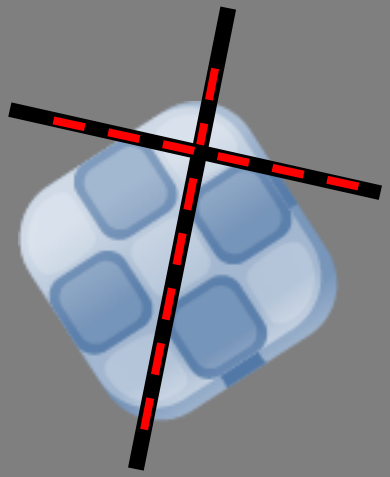

1.請想一想答案。
2.再按一下答案。

翰林出版

六隻小老鼠分餅乾，哪一種方法才會剛好等分呢？

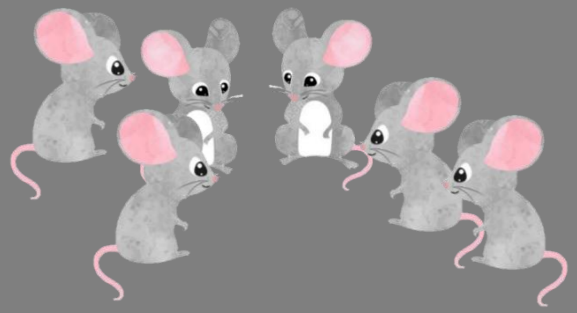

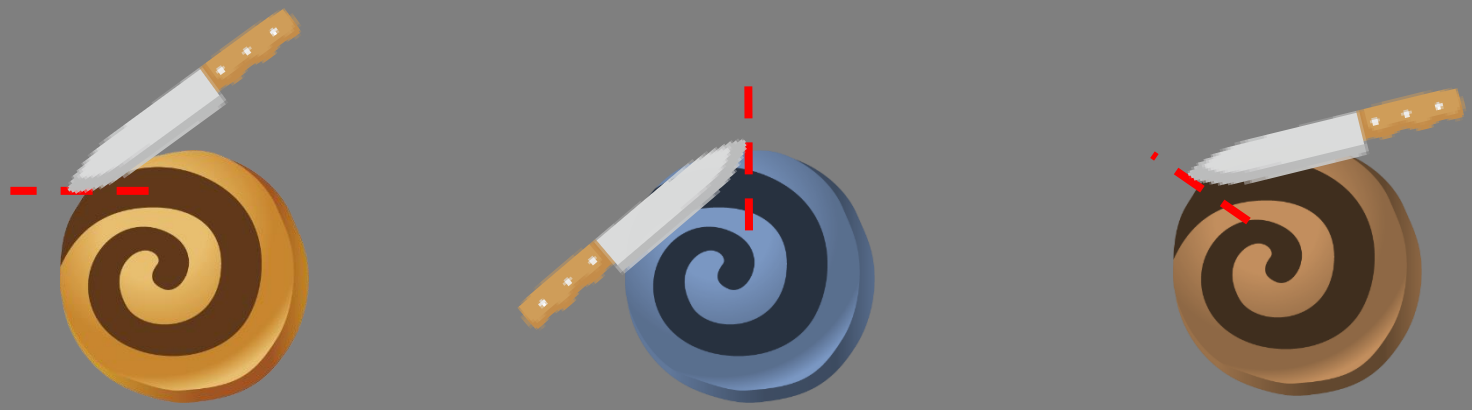

1.請想一想答案。
2.再按一下答案。

翰林出版

六隻小老鼠分餅乾，哪一種方法才會剛好等分呢？

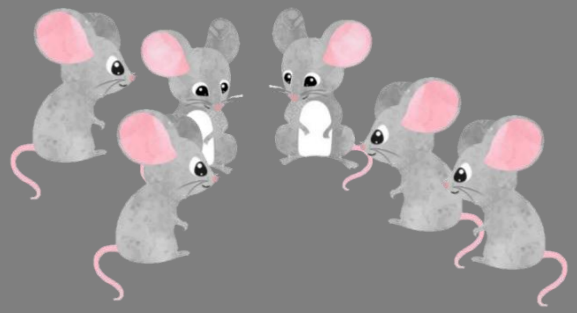

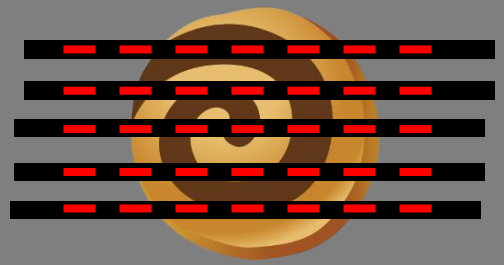

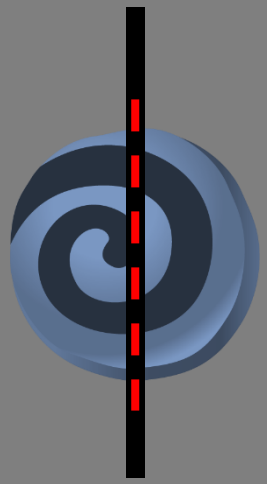

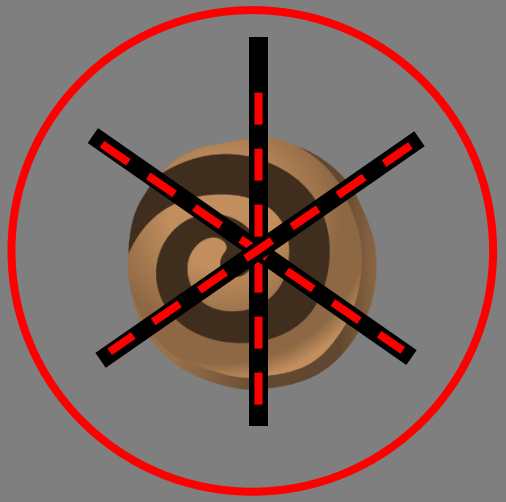

1.請想一想答案。
2.再按一下答案。

翰林出版

六隻小老鼠分餅乾，哪一種方法才會剛好等分呢？

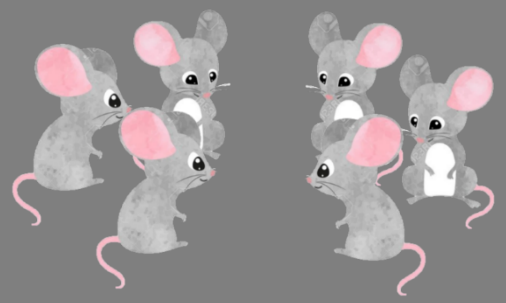

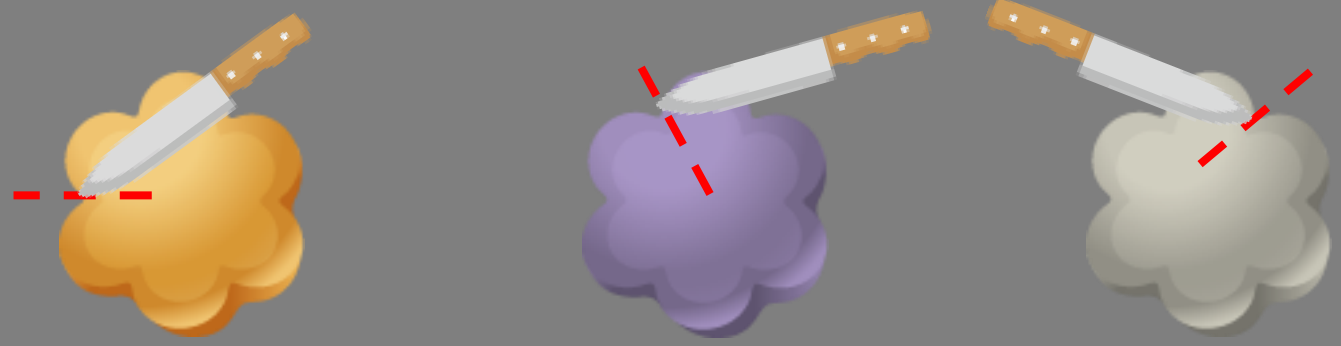

1.請想一想答案。
2.再按一下答案。

翰林出版

六隻小老鼠分餅乾，哪一種方法才會剛好等分呢？

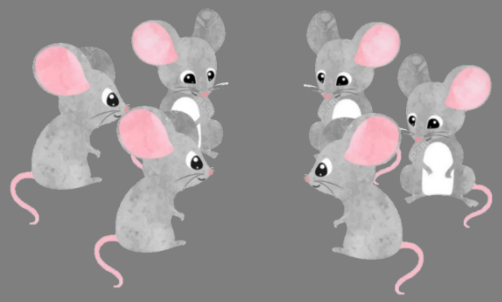

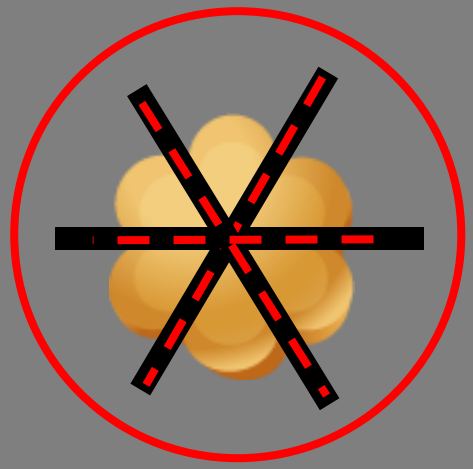

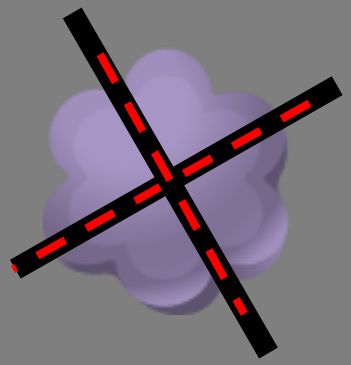

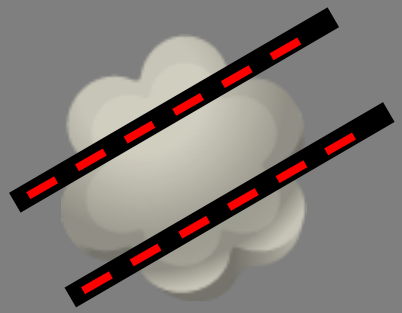

1.請想一想答案。
2.再按一下答案。

翰林出版

兩隻小老鼠分餅乾，哪一種方法才會剛好等分呢？

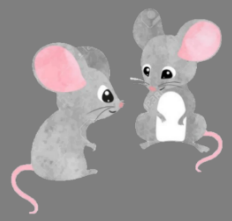

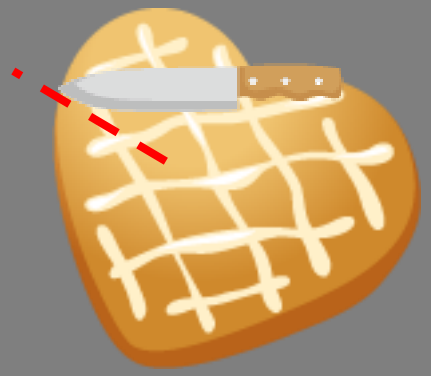

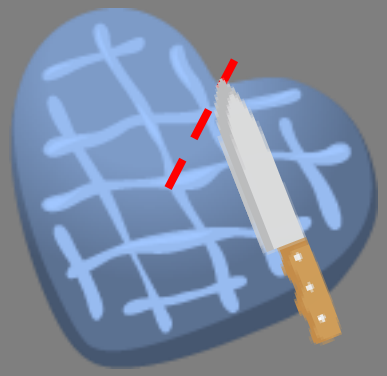

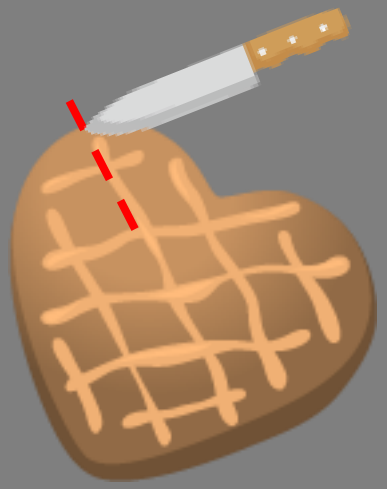

1.請想一想答案。
2.再按一下答案。

翰林出版

兩隻小老鼠分餅乾，哪一種方法才會剛好等分呢？

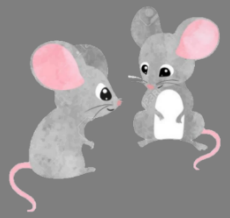

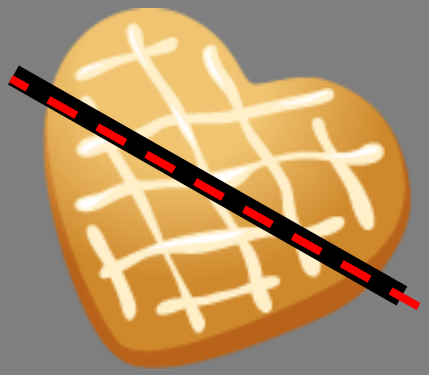

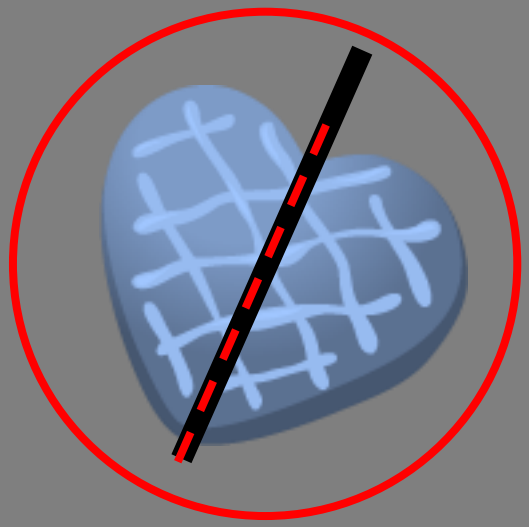

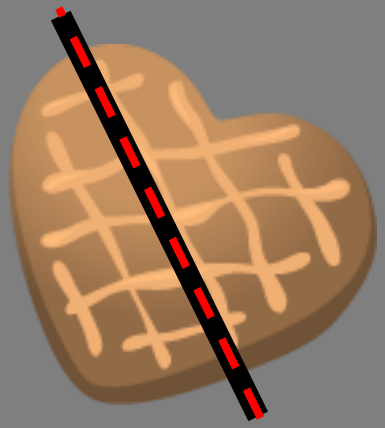

1.請想一想答案。
2.再按一下答案。

翰林出版

八隻小老鼠分餅乾，哪一種方法才會剛好等分呢？

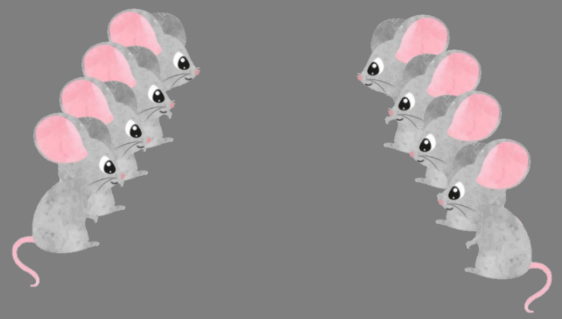

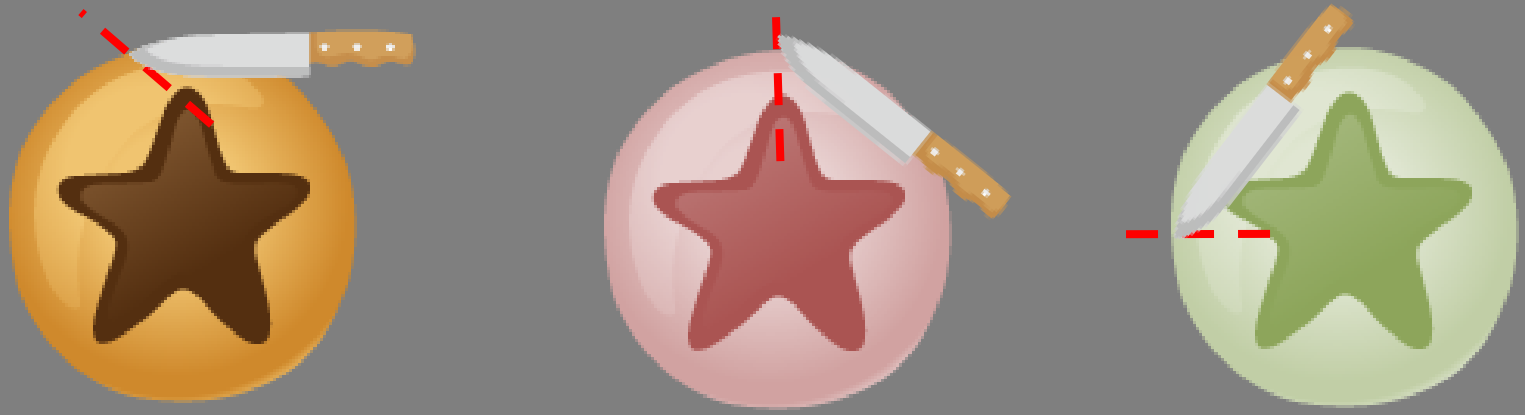

1.請想一想答案。
2.再按一下答案。

翰林出版

八隻小老鼠分餅乾，哪一種方法才會剛好等分呢？

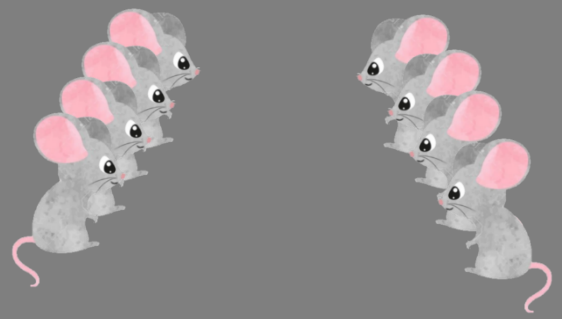

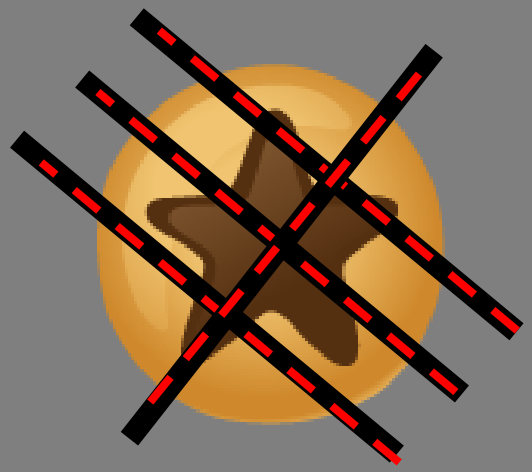

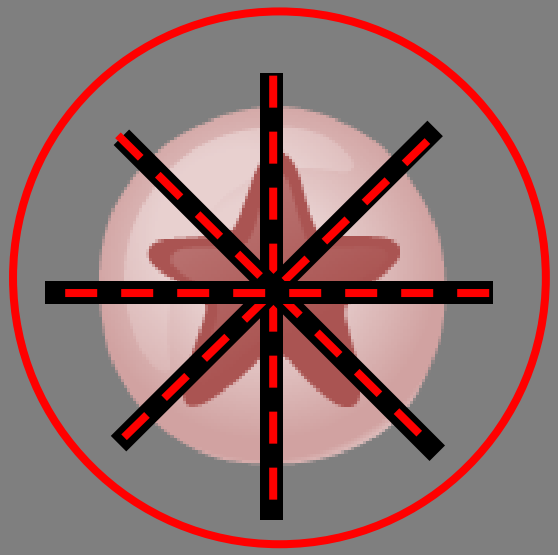

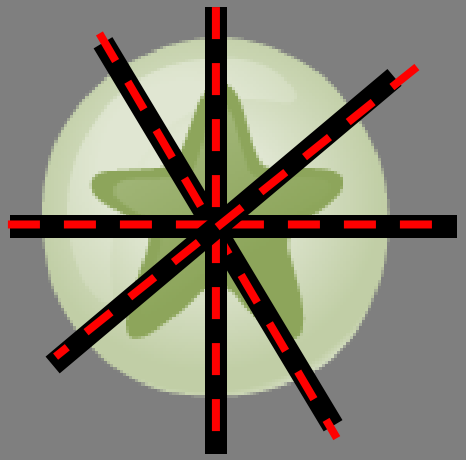

1.請想一想答案。
2.再按一下答案。

辛苦了！

下課了！

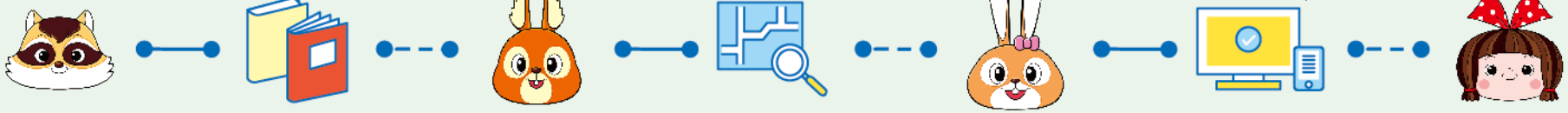